University of Nevada, Las Vegas Computer Science 456/656 Spring 2021

Assignment 2: Due Friday September 16 2022, 11:59 PM

Name:_____

You are permitted to work in groups, get help from others, read books, and use the internet. Turn in the assignment in the manner given to you by our grader, Janeen Sudiacal.

1. True or False. T = true, F = false, and O = open, meaning that the answer is not known science at this time. In the questions below, $\mathcal{P}$ and $\mathcal{NP}$ denote $\mathcal{P}$-TIME and $\mathcal{NP}$-TIME, respectively.

   (i) _____ The language $\{a^n b^n \mid n \geq 0\}$ is context-free.

   (ii) _____ The language $\{a^n b^n c^n \mid n \geq 0\}$ is context-free.

   (iii) _____ The language $\left\{a^i b^j c^k \mid j = i + k\right\}$ is context-free.

   (iv) _____ The intersection of any two regular languages is regular.

   (v) _____ The intersection of any regular language with any context-free language is context-free.

   (vi) _____ The intersection of any two context-free languages is context-free.

   (vii) _____ If L is a context-free language over an alphabet with just one symbol, then L is regular.

   (viii) _____ The set of strings that your high school algebra teacher would accept as legitimate expressions is a context-free language.

   (ix) _____ Every language accepted by a non-deterministic machine is accepted by some deterministic machine.

   (x) _____ The language $\{a^n b^n c^n d^n \mid n \geq 0\}$ is recursive.

   (xi) _____ The language $\{a^n b^n c^n \mid n \geq 0\}$ is in the class $\mathcal{P}$-TIME.

   (xii) _____ There exists a polynomial time algorithm which finds the factors of any positive integer, where the input is given as a binary numeral.

   (xiii) _____ Every problem that can be mathematically defined has an algorithmic solution.

   (xiv) _____ Every $\mathcal{NP}$ language is decidable.

   (xv) _____ The intersection of two $\mathcal{NP}$ languages must be $\mathcal{NP}$.

   (xvi) _____ $\mathcal{P} = \mathcal{NP}$.

   (xvii) _____ $\mathcal{NP} = \mathcal{P}$-SPACE

   (xviii) _____ Primality, using binary numerals, is $\mathcal{P}$-TIME.

   (xix) _____ Every context-free language is in $\mathcal{P}$.

(xx) _____ There exists a polynomial time algorithm which finds the factors of any positive integer, where the input is given as a unary ("caveman") numeral.

(xxi) _____ Every bounded function is recursive.

We say that a function f is *bounded* if there is a constant K such that $|f(n)| \leq K$ for all n.

(xxii) _____ If L is $\mathcal{NP}$ and also co-$\mathcal{NP}$, then L must be $\mathcal{P}$.

(xxiii) _____ If L is RE (recursively enumerable) and also co-RE, then L must be recursive.

(xxiv) _____ Every language is enumerable.

(xxv) _____ If a language L is undecidable, then there can be no machine that enumerates L.

(xxvi) _____ There exists a mathematical proposition that can be neither proved nor disproved.

(xxvii) _____ There is a non-recursive function which grows faster than any recursive function.

(xxviii) _____ There exists a machine that runs forever and outputs the string of decimal digits of π (the well-known ratio of the circumference of a circle to its diameter).

(xxix) _____ For every real number x, there exists a machine that runs forever and outputs the string of decimal digits of x.

(xxx) _____ There is a polynomial time algorithm which determines whether any two regular expressions are equivalent.

(xxxi) _____ The set of real numbers is enumerable, that is, countable.

(xxxii) _____ The set of equivalence classes of deterministic abstract machines is enumerable, that is, countable.

Recall that two deterministic abstract machines are *equivalent* if, given the same input (possibly empty input), either they both halt or neither halts, and they give the same output (possibly empty output).

2. The handout *finiteAutomata.pdf* contains 16 figures, each accompanied by an exercise. Work the exercises for Figures 1, 2, 3, 5, 10, 15.

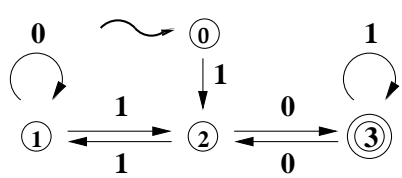

Figure 1: Describe the language accepted by this DFA. The word "numeral" should be in your answer.

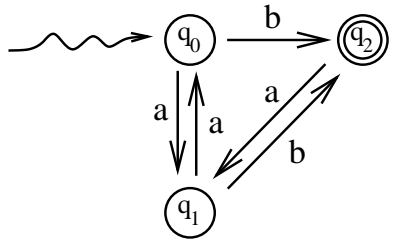

Figure 2: Draw an equivalent minimal DFA

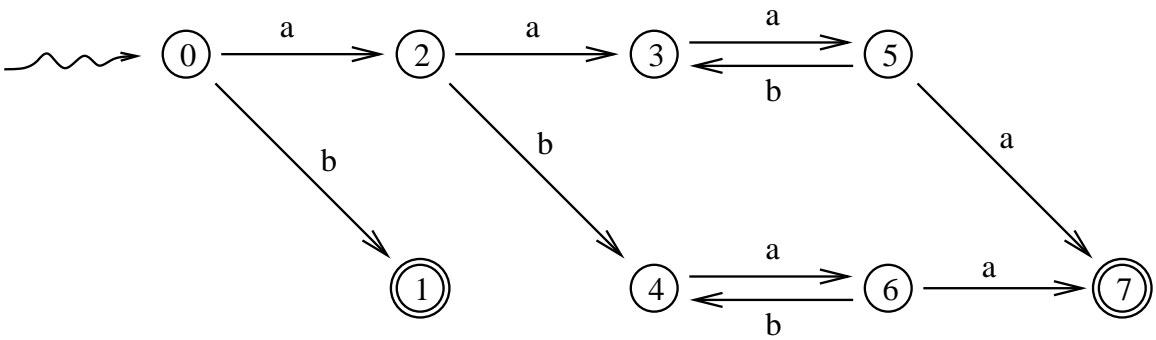

Figure 3: Minimize this DFA.

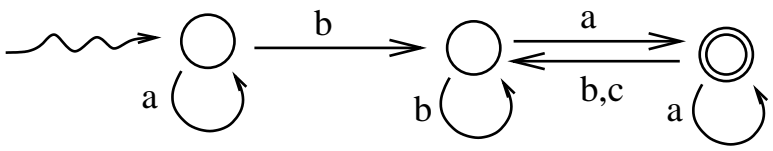

Figure 5: Write a regular expression for the language accepted by this DFA.

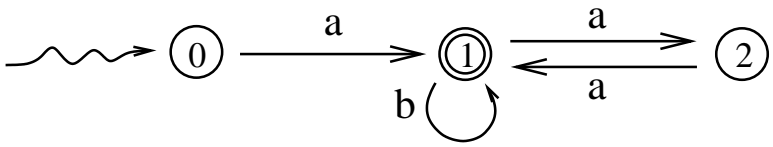

Figure 10: Write a regular expression for the language accepted by this DFA.

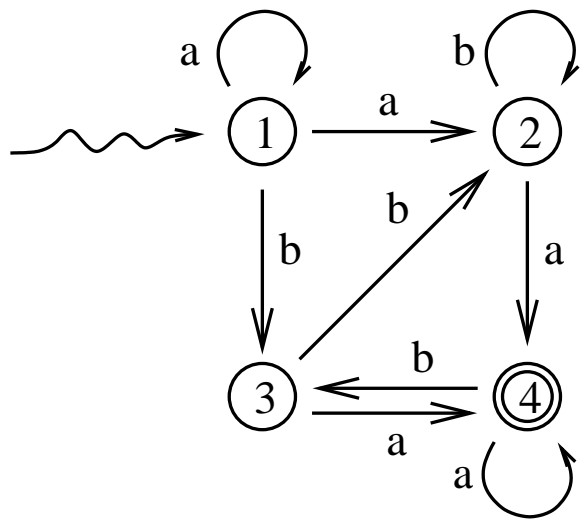

Figure 15: Give a right-linear grammar for the language accepted by this NFA.

3. Please help me make a very important decision! As you know, the question of whether there is a $\mathcal{P}$–TIME algorithm which finds the factors of an integer is one of the most important unsolved problems in computation theory. In fact, the security of RSA encryption, which is used many times every day, depends on the hypothesis that no such algorithm exists.

   After many years of work, I have found an algorithm for the problem. Here is my code:

```
void primefactors(int n)
 // lists prime factors of n separated by commas
 {
  int f = 2;
  while (n%f != 0) f++;
   if(f == n) cout << n << endl; // n is prime
   else if(n%f == 0) // f is a prime factor of n
    {
     cout << f << ",";
     primefactors(n/f);
    }
 }
```

   You can easily see that the running time of the code is $O(n)$, which is certainly polynomial!

   I could either publish this result and become insanely famous, or keep it to myself (I'm sure you won't tell) and become insanely rich breaking RSA encryption for enormous fees. What should I do?