University of Nevada, Las Vegas Computer Science 456/656 Spring 2022

Assignment 3: Due Monday March 7 2022

Name:_____

You are permitted to work in groups, get help from others, read books, and use the internet. You will receive a message from our graduate assistant telling you how to turn in the assignment.

1. Which of the following Boolean expressions are satisfiable? Show the truth tables.

   (a) $x + !\,x$

   (b) $x * !\,x$

   (c) $(x + y) * (!\,x + !\,y)$

   (d) $!\,(x \Rightarrow y) \Rightarrow !\,y$

   (e) $!\,(z \Rightarrow (!\,x * y))$

   (f) $((x * !\,y) * !\,z) * (x \Rightarrow (y + z))$

2. Draw a diagram for a DPDA which accepts the language over $\{a, b\}$ of all strings with equal numbers of a's and b's. Assume that the input string contains the end-of-file symbol \$.

3. Fill in the matrix below. Each answer is T or F, not O.

A Known to be $\mathcal{P}$-TIME.

B Known to be $\mathcal{NP}$.

C Known to be $\mathcal{NP}$-complete.

D Known to be $co-\mathcal{NP}$.

E Known to be $\mathcal{P}$-SPACE.

F Known to be decidable.

G Known to be undecidable.

	A	B	C	D	E	F	G
Regular grammar membership	T	T	F	T	T	T	F
CF grammar membership							
CF grammar equivalence							
SAT	F	T	T	F	T	T	F
3-SAT							
2-SAT							
4-SAT							
Independent set							
Partition							
Knapsack							
Rush Hour							
co-Rush Hour							
Polygon placement							
Mover's problem							
Factoring							
Traveling Salesman							
DFA equivalence							
NFA equivalence							
Regular expression equivalence							
Halting problem							
Primality							

Definitions of some problems and languages.

- Polygon placement. A given set of polygons can be placed in a given bigger polygon without overlap.
- Mover's problem. A given set of polygons, starting outside the room, can be moved into a room with a door, such that no overlap is permitted at any time during the move.
- Factoring. Given binary numerals $\langle n \rangle$ and $\langle a \rangle$, n has a prime factor greater than a.
- Rush Hour. Given a configuration of the cars in a parking lot, the red car can be moved out.
- co-Rush Hour. Given a configuration of the cars in a parking lot, the red car cannot be moved out.
- Primality. A given binary numeral represents a prime number.

4. The following CF grammar generates all non-empty strings over $\{a, b\}$ which have equal numbers of a's and b's. However, it is not CNF. Give a CNF grammar for the same language.
   $S \to aSbS$
   $S \to abS$
   $S \to aSb$
   $S \to ab$
   $S \to bSaS$
   $S \to bSa$
   $S \to baS$
   $S \to ba$

5.

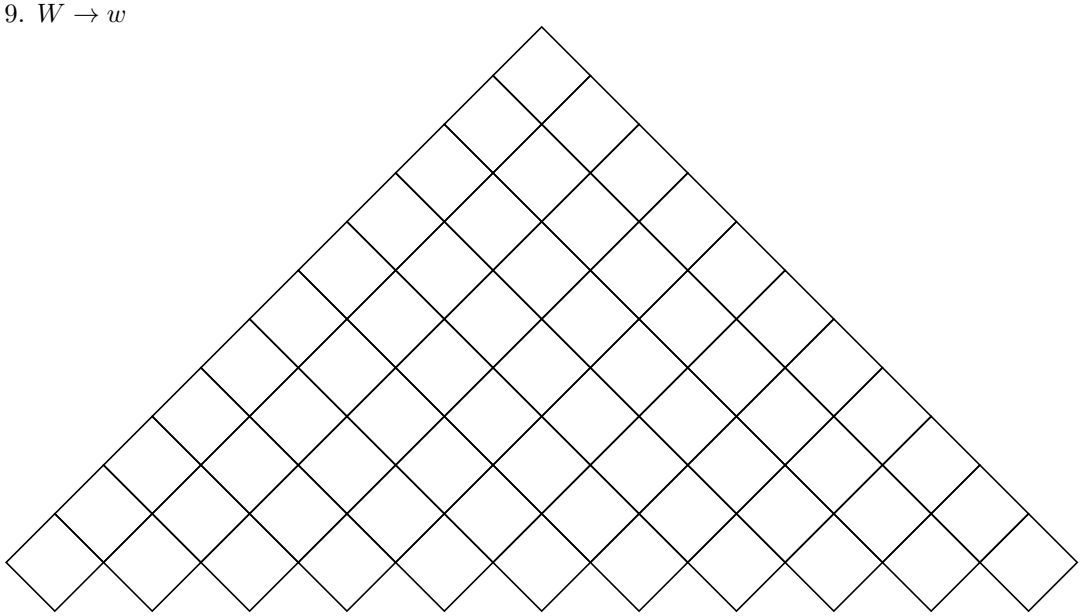

Use the CYK algorithm to decide whether the string *iwiiaewiaea* is generated by this CNF grammar by filing in the diagram below. Be sure to complete every cell.
   1. $S \to a$
   2. $S \to WS$
   3. $S \to IS$
   4. $S \to XY$
   5. $X \to IS$
   6. $Y \to ES$
   7. $I \to i$
   8. $E \to e$
   9. $W \to w$

6.

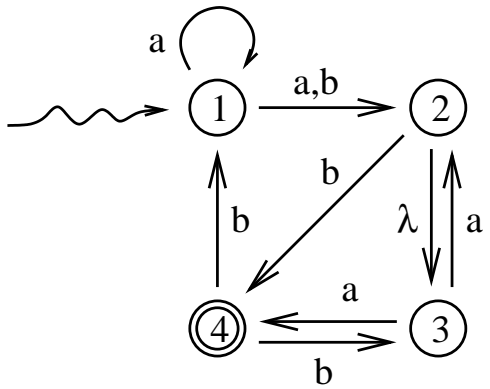

Give a regular grammar for the language accepted by the follwing NFA.

7.

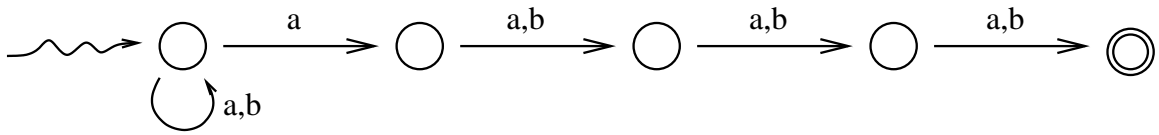

Find a DFA equivalent to the following NFA.

8. Give a $\mathcal{P}$-TIME reduction of the subset sum problem to the partition problem.